Name : _____ Date : _____

# Let's count all the flags!

Circle the correct number

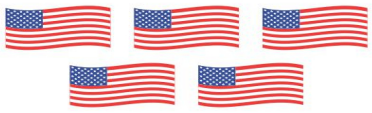

| | | |
|---|---|---|
| 5 | 8 | 2 |

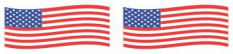

| | | |
|---|---|---|
| 2 | 3 | 7 |

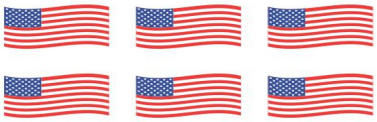

| | | |
|---|---|---|
| 6 | 4 | 7 |

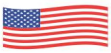

| | | |
|---|---|---|
| 1 | 4 | 6 |

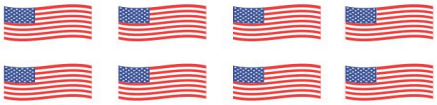

| | | |
|---|---|---|
| 6 | 8 | 3 |

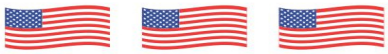

| | | |
|---|---|---|
| 3 | 5 | 1 |

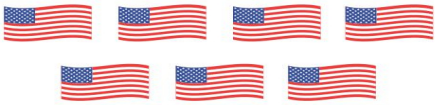

| | | |
|---|---|---|
| 7 | 4 | 6 |

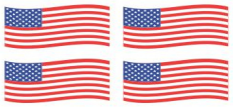

| | | |
|---|---|---|
| 4 | 3 | 8 |