Name:

Date:

EASTER EGG FRACTIONS

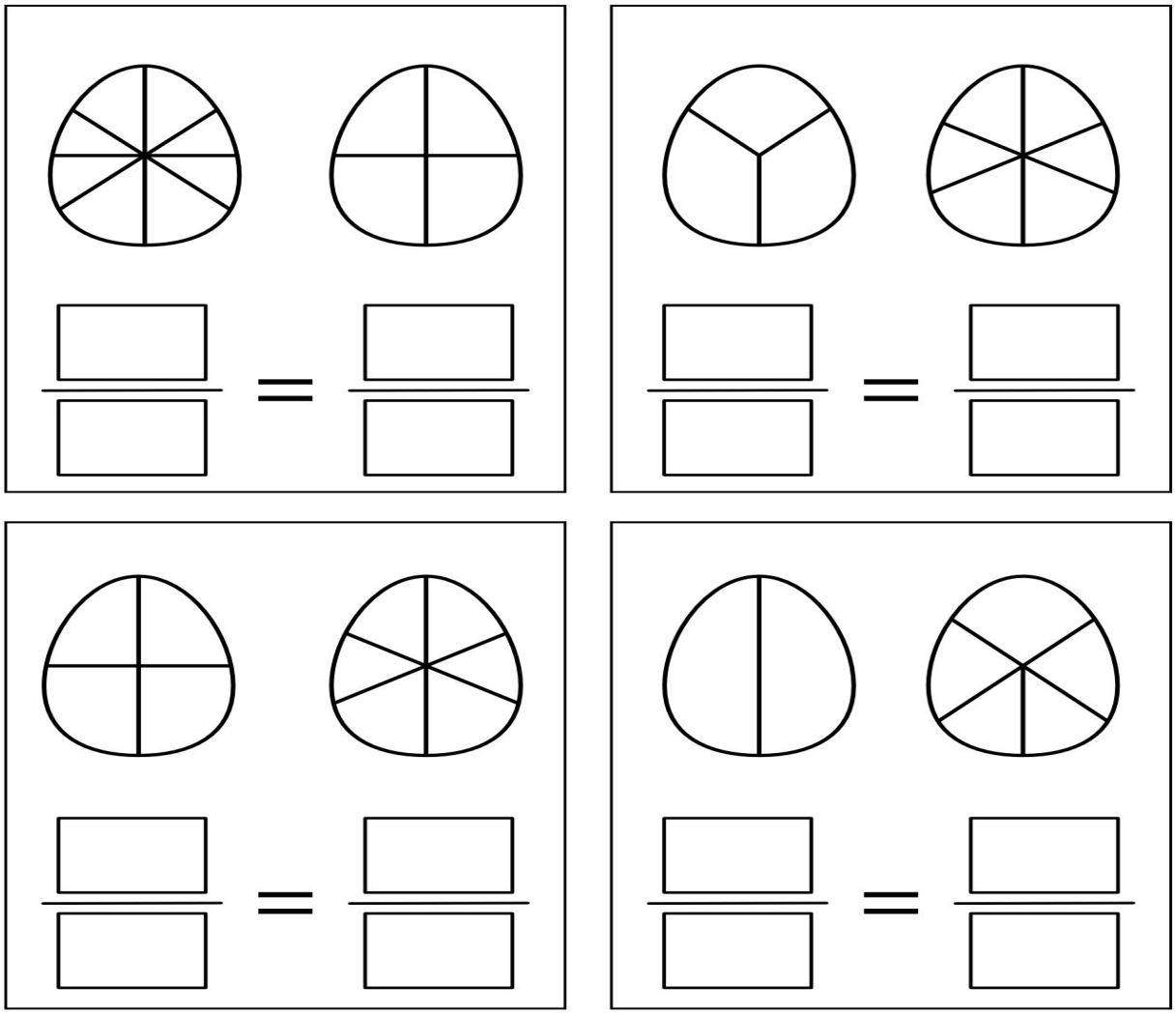

Write the numerators and denominators of the equivalent fractions.