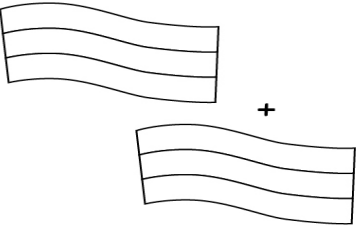


Name: _____

Date: _____


MATH

Write the correct answer.




+


= 6



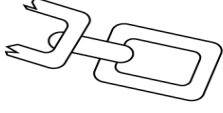
+



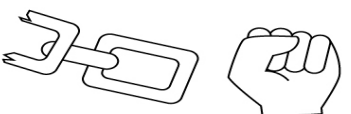

= 5





+




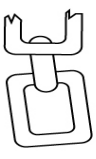
= 3



=

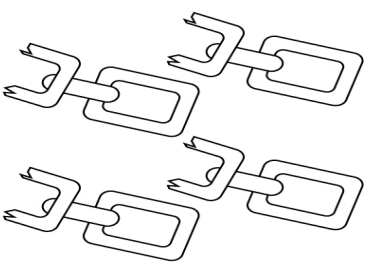
=


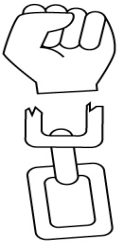
=

=



=

=