Name:

Date:

Count the Superheroes

Count how many superheroes are in each group and circle the correct number.

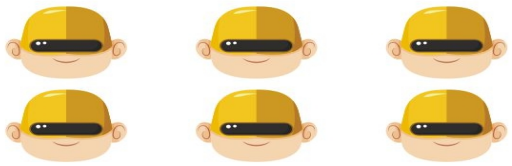

4 5 6

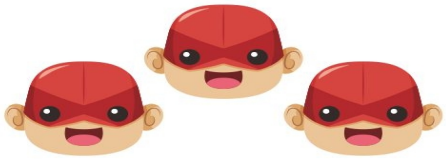

4 3 2

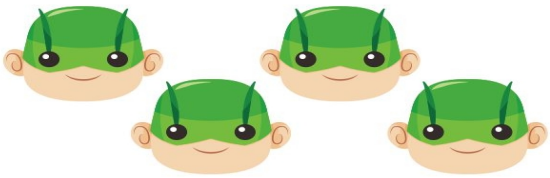

5 6 4

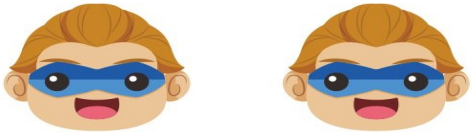

2 1 3

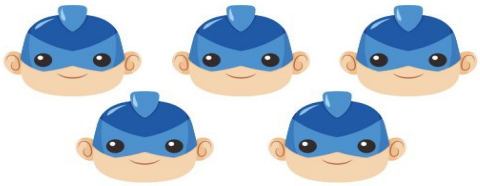

4 5 6

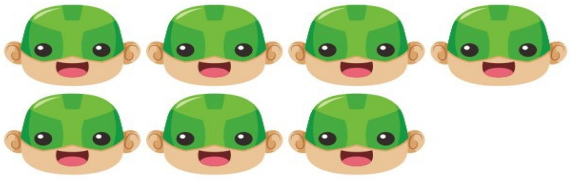

6 7 5