Name: _____

Can you tell the time to the nearest quarter hour?
Worksheet 5.

1. 2. 3. 4.

5. 6. 7. 8.

9. 10. 11. 12.