Name: _____

Can you tell the time to the nearest quarter hour?
Worksheet 3

1. 8:00
2. 8:30
3. 5:15
4. 8:45

5. 11:15
6. 8:15
7. 8:00
8. 12:15

9. 12:00
10. 10:00
11. 10:45
12. 8:45