Directions: Measure each angle using a protractor. Write the angle's measurement. Label the angles as acute, obtuse, right, or straight.

1.

2.

3.

4.

5.

6.

7.

8.

9.

10.