Name _____ Date_____

Write the value of the tens on the first blank and the value of the ones on the next blank. Then write the number they make on the last line. Use the picture for help.

1. 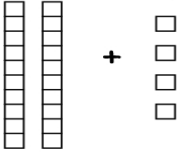 = _____ + _____ = _____

2. 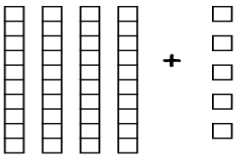 = _____ + _____ = _____

3. 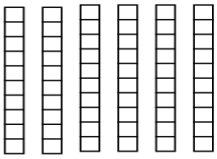 = _____ + _____ = _____

4. 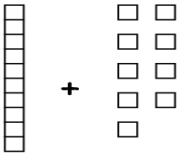 = _____ + _____ = _____

5. 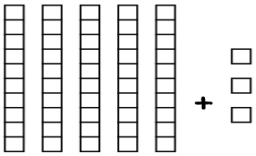 = _____ + _____ = _____