Name: _____ Date: _____

Write the Time

Write the time below each clock.

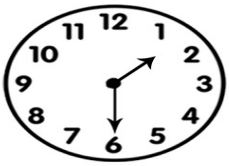

:

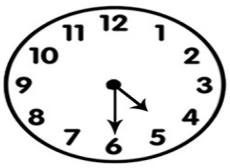

:

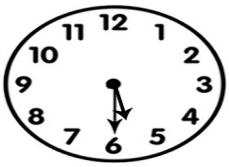

:

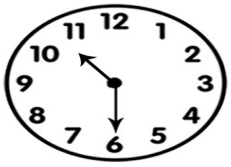

:

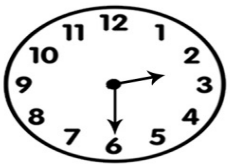

:

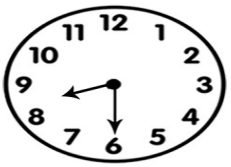

:

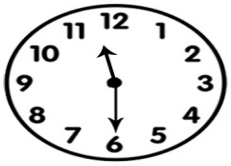

:

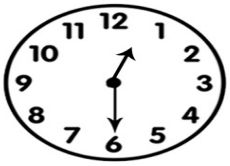

:

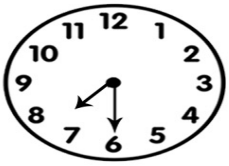

: