Name: _____ Date: _____

Telling Time: Half Hour

Write the correct line in the box below each clock

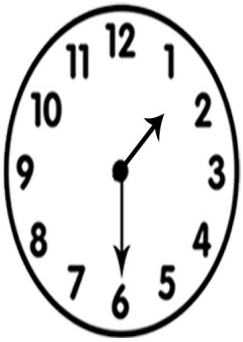

:30

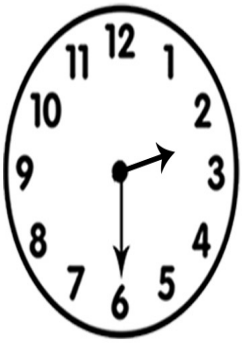

:30

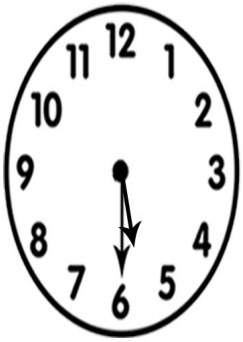

:30

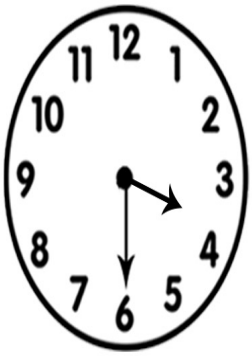

:30

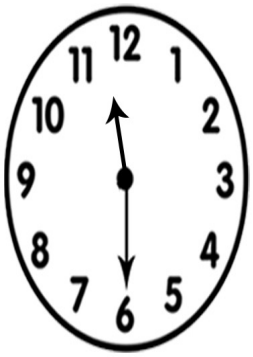

:30

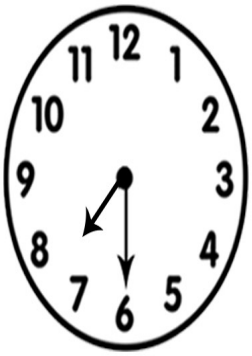

:30