EnchantedLearning.com

Subtract Groups of Pets

Name_____

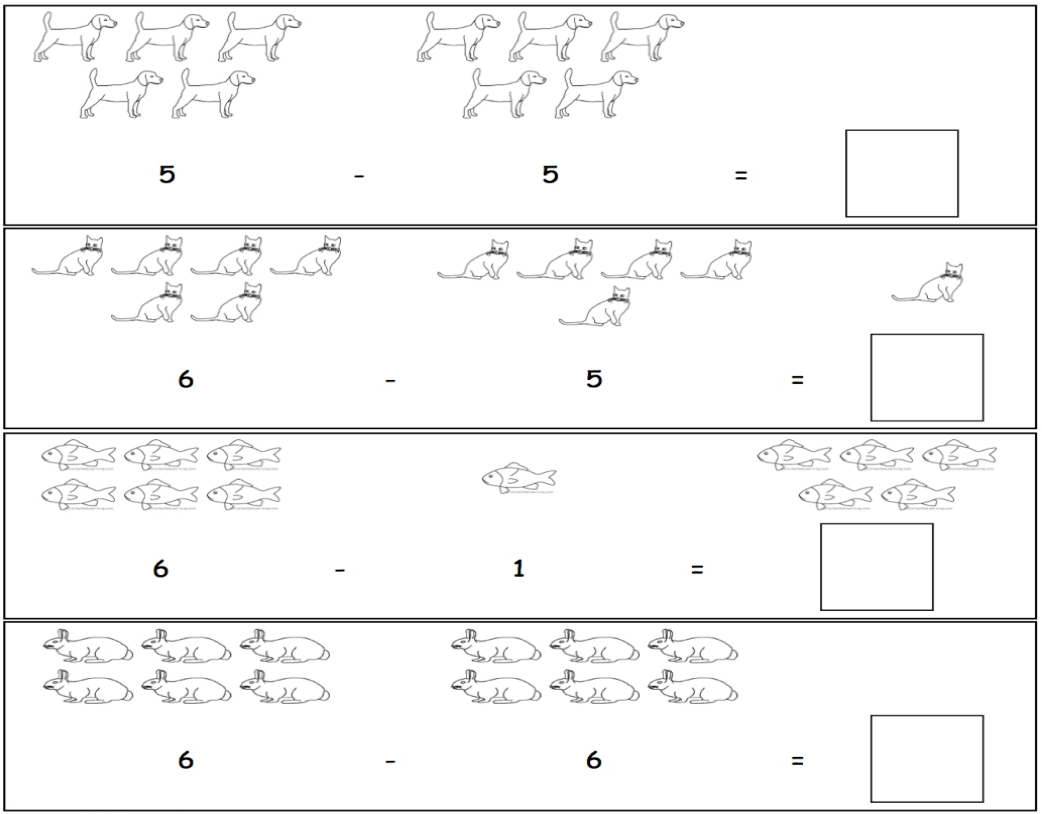

Subtract the groups of pets and write the answers.

Copyright ©2012 EnchantedLearning.com