Fractions
Number Line

Name:
Date:

Label the missing fraction on the number line.

1. 0, $\frac{1}{2}$, ☐, 1

2. 0, $\frac{1}{6}$, ☐, $\frac{3}{6}$, $\frac{4}{6}$, $\frac{5}{6}$, 1

3. 0, ☐, 1

4. 0, $\frac{1}{8}$, $\frac{2}{8}$, $\frac{3}{8}$, ☐, 1

5. 0, ☐, $\frac{2}{4}$, $\frac{3}{4}$, 1

6. 0, $\frac{1}{8}$, $\frac{2}{8}$, $\frac{3}{8}$, $\frac{4}{8}$, ☐, $\frac{6}{8}$, $\frac{7}{8}$, 1

[illegible]