Level: Fourth Grade Name: _____

Measure the Angles

Directions: Find the measurement of each unknown complementary and supplementary angle.

What is the measurement of ∠ EGF? 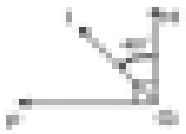 _____ °	What is the measurement of ∠ ABC? 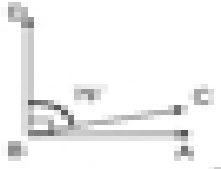 _____ °	What is the measurement of ∠ XYZ? 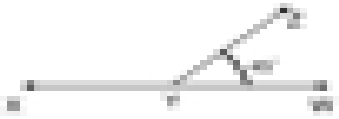 _____ °
What is the measurement of ∠ PIQ? 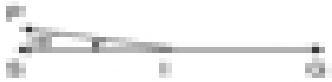 _____ °	What is the measurement of ∠ RNT? 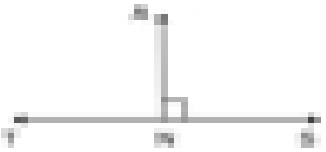 _____ °	What is the measurement of ∠ NMO? 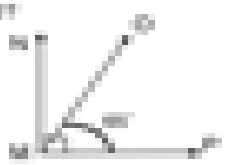 _____ °
What is the measurement of ∠ LIP? 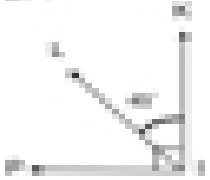 _____ °	What is the measurement of ∠ REO? 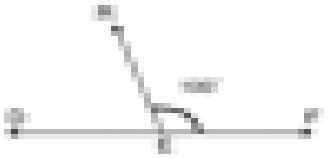 _____ °	What is the measurement of ∠ MOP? 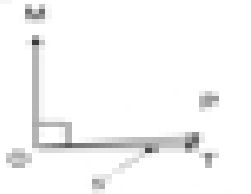 _____ °

Standard: Math / Measurement & Data 1.4.MD.7 (www.CoreCommonStandards.com)