Level: First Grade Name: _____

Fact Families

Directions: Solve the addition and subtraction equations in each house. Do you notice a pattern?

8 + 2 =____ 2 + 8 =____ 10 - 8 =____ 10 - 2 =____	6 + 7 =____ 7 + 6 =____ 13 - 7 =____ 13 - 6 =____
9 + 2 =____ 2 + 9 =____ ____ - 9 =____ ____ - 2 =____	14 + 5 =____ 5 + 14 =____ ____ - 5 =____ ____ - 14 =____
4 + 8 = ____ 8 + 4 = ____ ____ - 8 =____ ____ - 4 =____	9 + 7 = ____ 7 + 9 = ____ ____ - 9 =____ ____ - 7 =____