Name _____

Ways to make 6

Color in the missing pips on each domino. Cut and paste number of pips used to complete the number sentence. Read each number sentence to your shoulder partner.

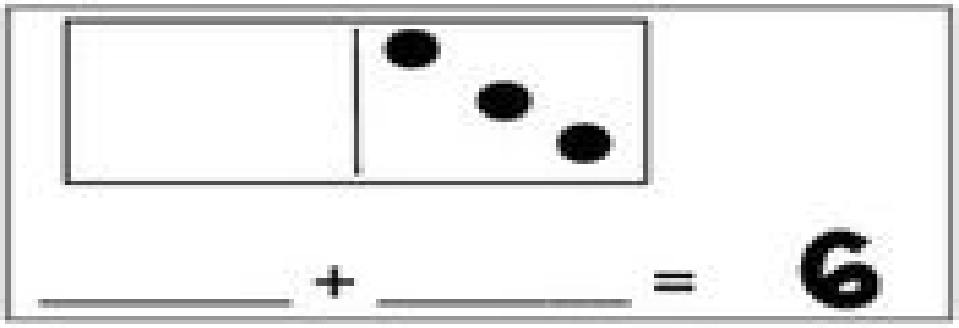

_____ + _____ = 6

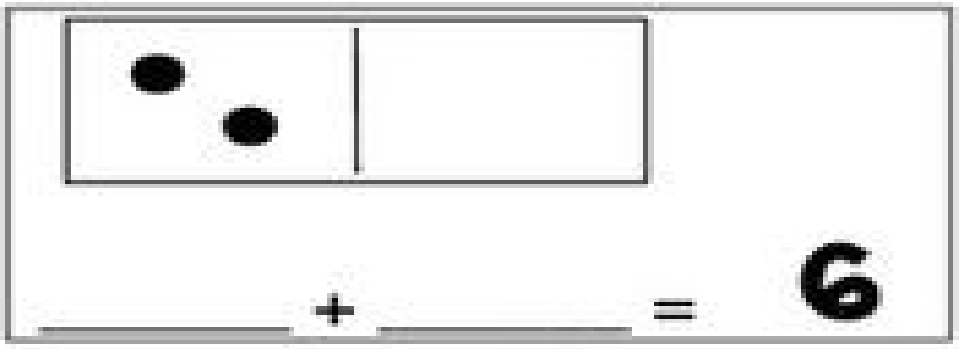

_____ + _____ = 6

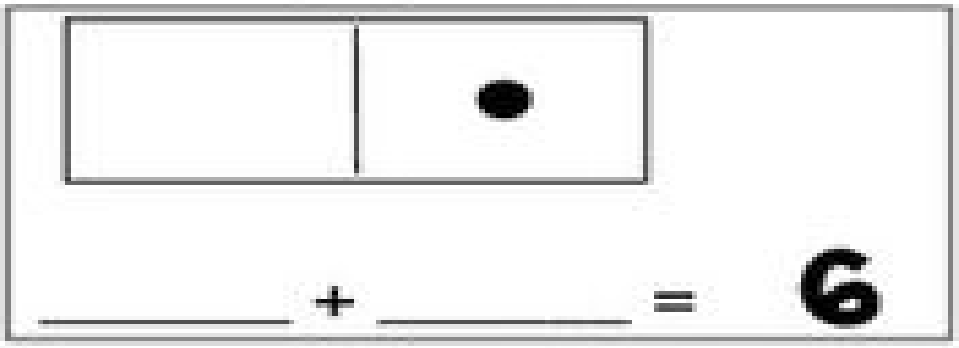

_____ + _____ = 6

3

4

5

2

1

3