Write each missing number.

1		3		5
6		8		10
11		13		15
16		18		20
21		23		25
26		28		30

www.Worksheetfun.com