Name_____

Parallel Lines and Transversals

Date_____ Period____

Identify each pair of angles as corresponding, alternate interior, alternate exterior, or consecutive interior.

1)

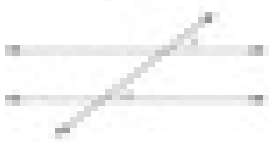

2)

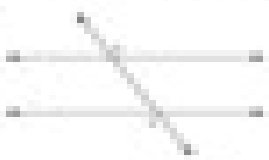

3)

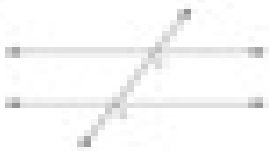

4)

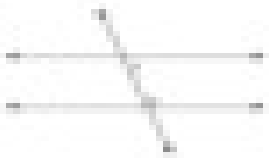

5)

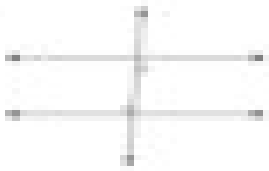

6)

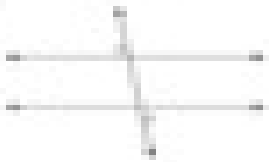

7)

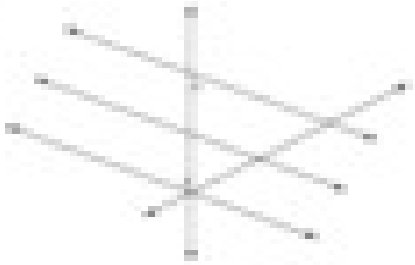

8)

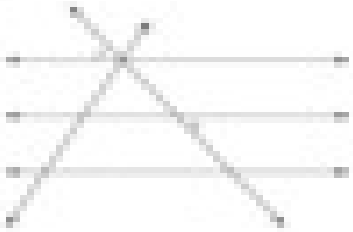