Name: _____

How many sides?

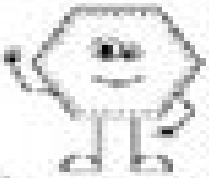

Count the sides on the shape and dab or color the matching numeral.

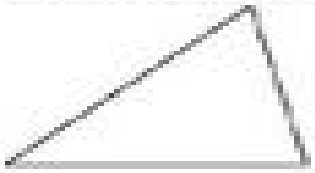 2 3 4	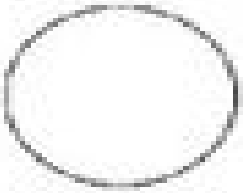 0 1 2	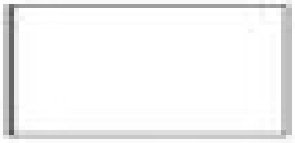 3 4 6
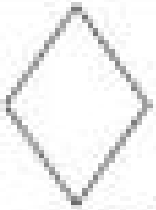 3 4 6	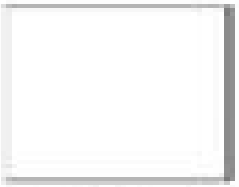 3 4 6	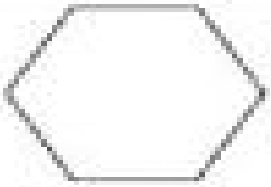 3 4 6
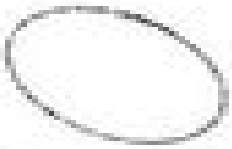 0 1 2	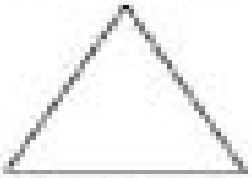 2 3 4	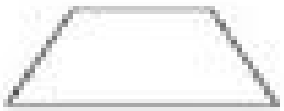 3 4 6