Name _____

Decimal Models

Identify decimal model amounts.

Write the decimal represented by the model.

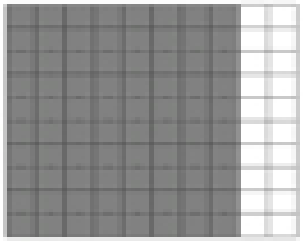

1. 0.80

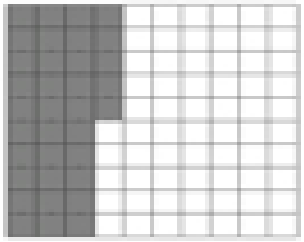

2. _____

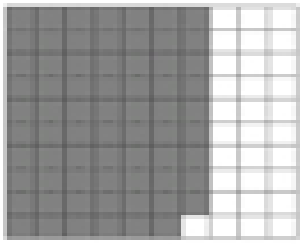

3. _____

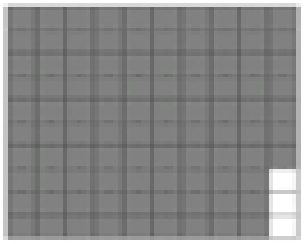

4. _____

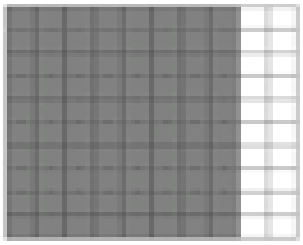

5. _____

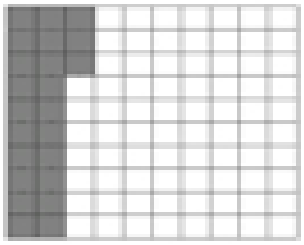

6. _____

Copyright © 2011 Savetz Publishing Inc. - www.InstantWorksheets.net