| | Figure 1 | Figure 2 | Figure 3 | Figure 4 |
|---|---|---|---|---|
| | 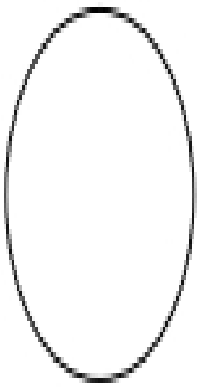 | 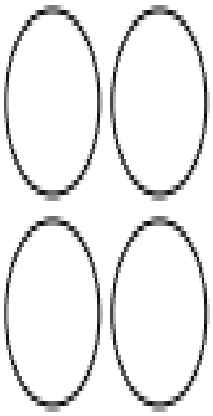 | 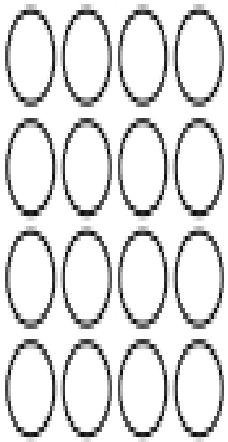 | 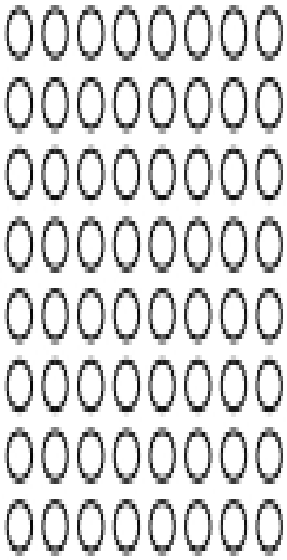 |
| Number of Circles | 1 | 4 | 16 | 64 |
| Diameter of Each Circle (in inches) | 1 | $\frac{1}{2}$ | $\frac{1}{4}$ | $\frac{1}{8}$ |