Reading Analog Clocks (A)

Read each time and write it in the space under the clock.

1.

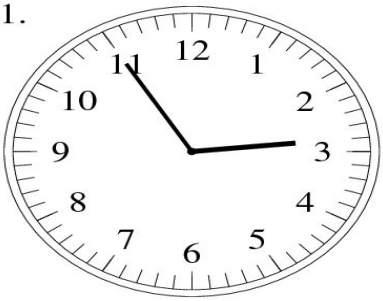

_____

2.

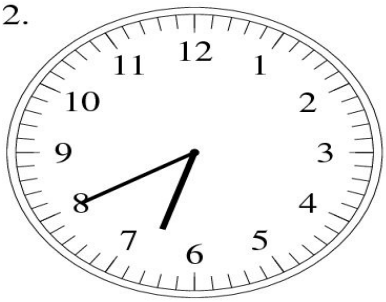

_____

3.

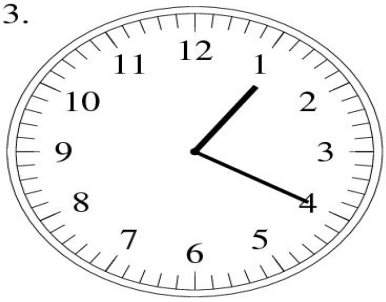

_____

4.

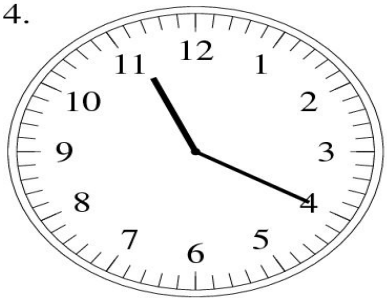

_____