Name: _____ **2.NBT.1**

Count the blocks. Write the number.

Counting Hundreds, Tens, and Ones

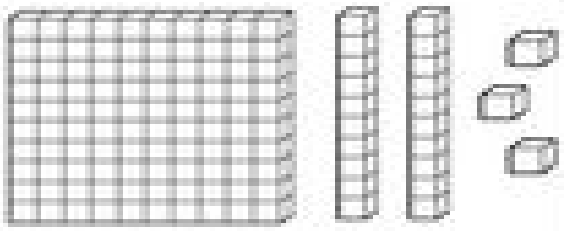

How many? _____

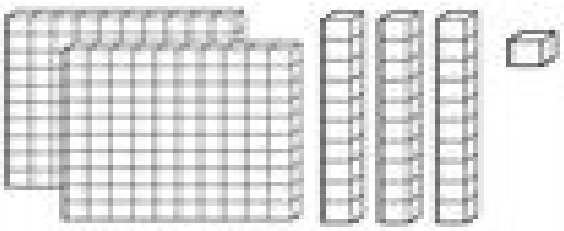

How many? _____

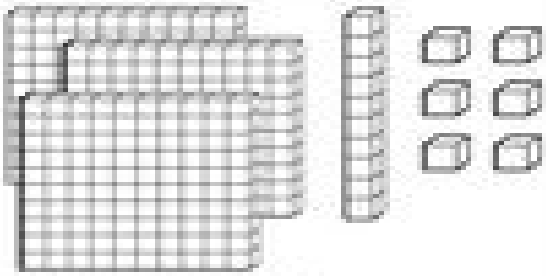

How many? _____

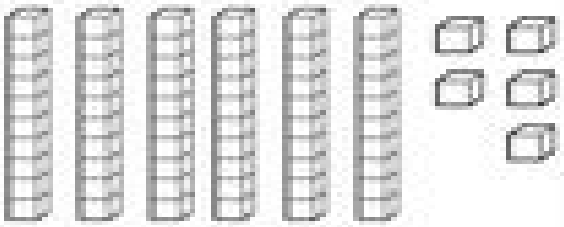

How many? _____

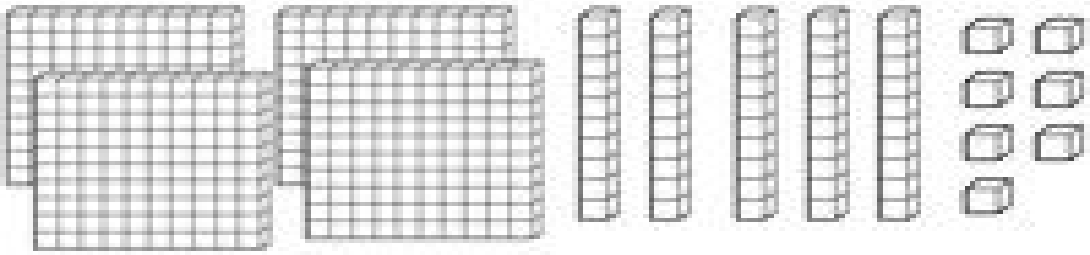

How many? _____

©Flower, 2006