Name:..... Date:.....

Use the number bonds to help you solve the problem.

| | |
|---|---|
| __+3=9 | __+1=5 |
| __+2=8 | 4+__=10 |
| 6+__=8 | 7+__=10 |
| __+2=7 | 9+__=10 |
| __+5=10 | 2+__=5 |