Name _____

More or Less Worksheet

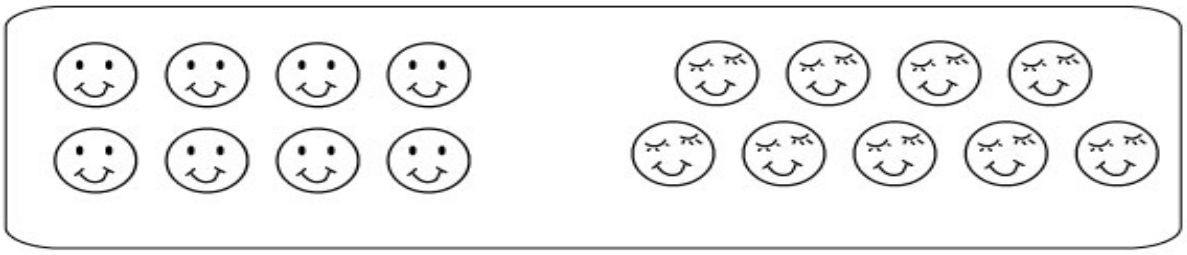

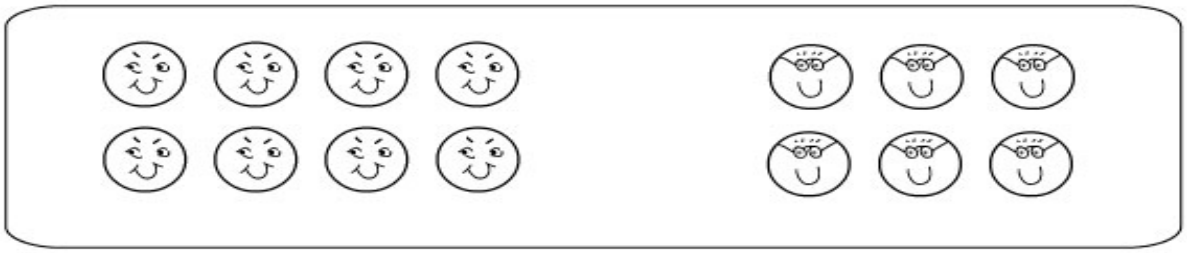

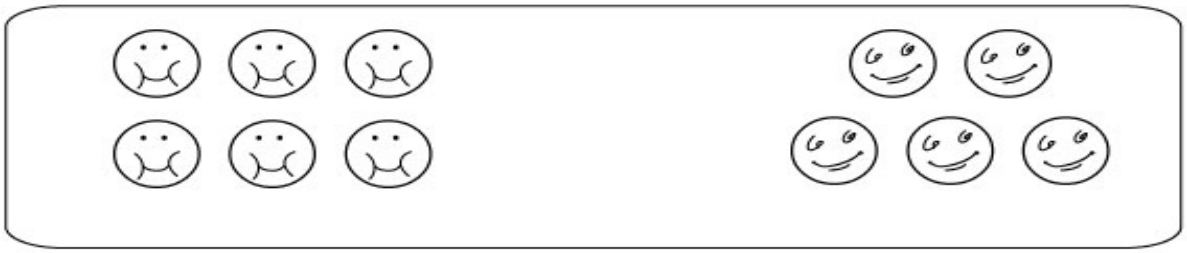

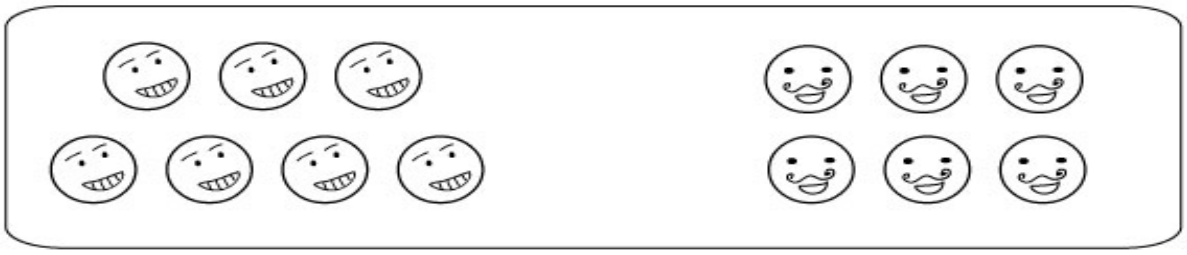

Directions: Circle the amount that has more.