Ordering

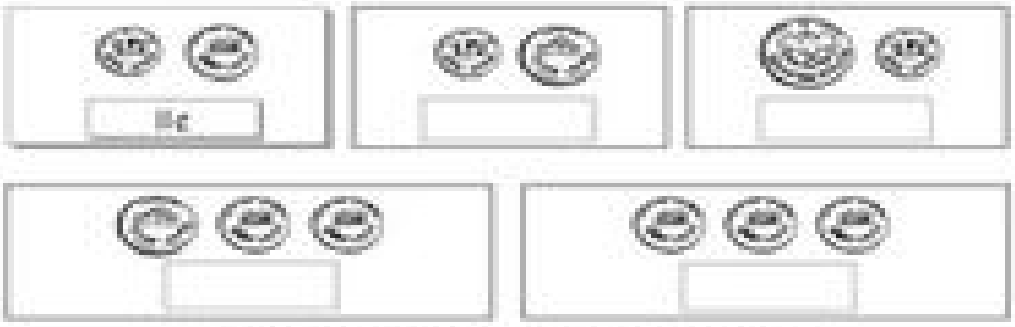

Find the totals.

Write the totals in order, greatest first.

1st	2nd	3rd 11¢	4th	5th

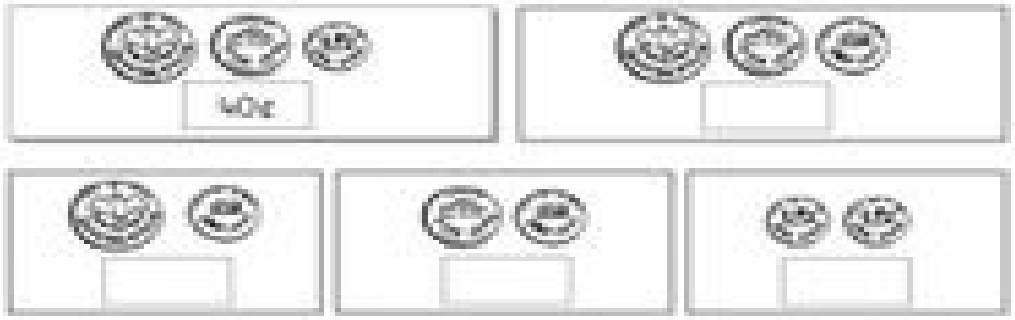

Find the totals.

Write the totals in order, smallest first.

1st	2nd	3rd	4th	5th 40¢

© DK Publishing [illegible]