


Name _____

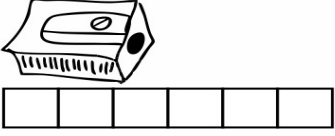
Date _____

BACK TO SCHOOL UNITS

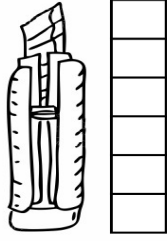
Write how many units each object is!




--- units



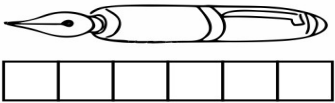
--- units




--- units



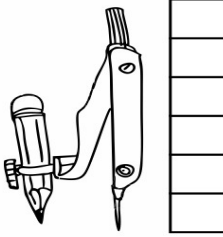
--- units



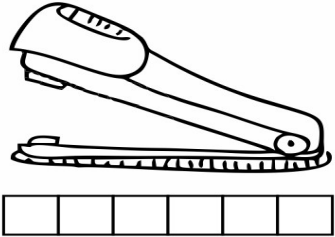
--- units



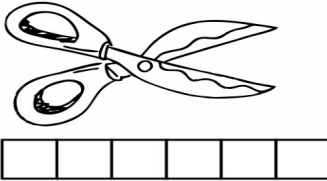
--- units



--- units



--- units



--- units