Reading Analog Clocks (A)

Read each time and write it in the space under the clock.

1.
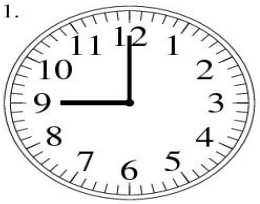

2.
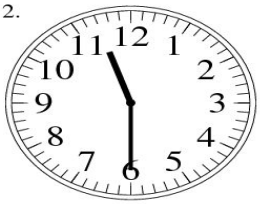

3.
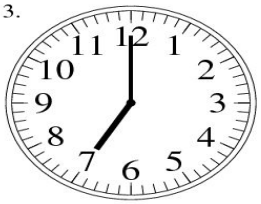

4.
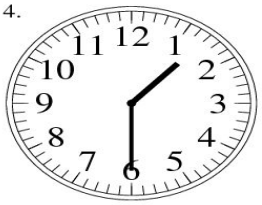

5.
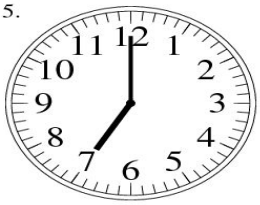

6.
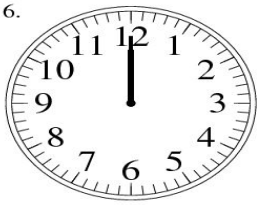

7.
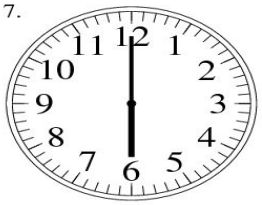

8.
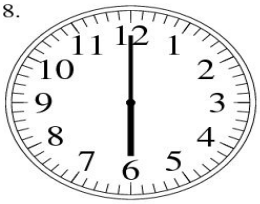

9.
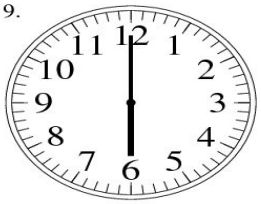

10.
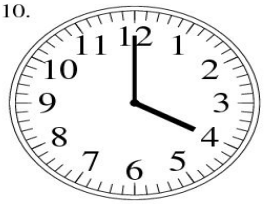

11.
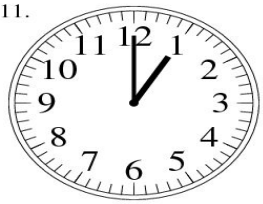

12.
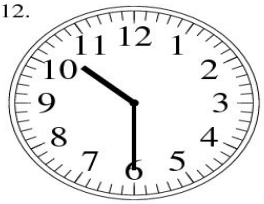