Name:_____

penny 1¢ 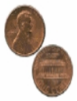	nickel 5¢ 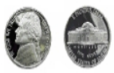	dime 10¢ 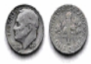	quarter 25¢ 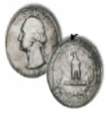
I have _____ pennies. The value of them is ____¢	I have _____ nickels. The value of them is ____¢	I have _____ dimes. The value of them is ____¢	I have _____ quarters. The value of them is ____¢