Name: _____

Mixed Numbers

Identify and name mixed numbers and improper fractions.

Write the mixed number and the improper fraction for each picture.

	Mixed Number	Improper Fraction
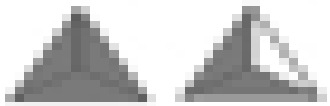	$1\frac{1}{4}$	$\frac{5}{4}$

	Mixed Number	Improper Fraction
1. 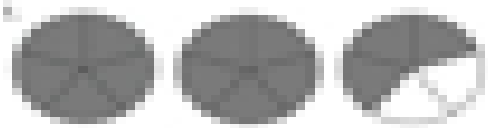		

	Mixed Number	Improper Fraction
2. 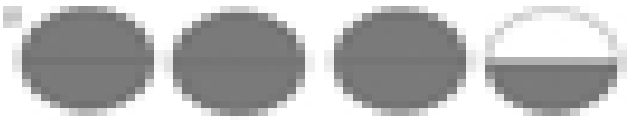		

	Mixed Number	Improper Fraction
3. 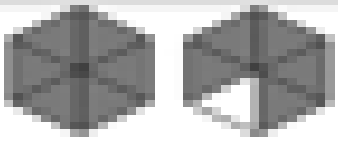		

	Mixed Number	Improper Fraction
4. 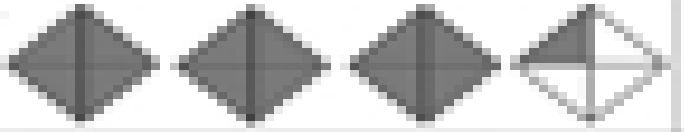		

Copyright © 2011 Dawn Publishing Inc. - www.mathworksheets.net