Bats in the Barn

I can find the number needed to make 10.

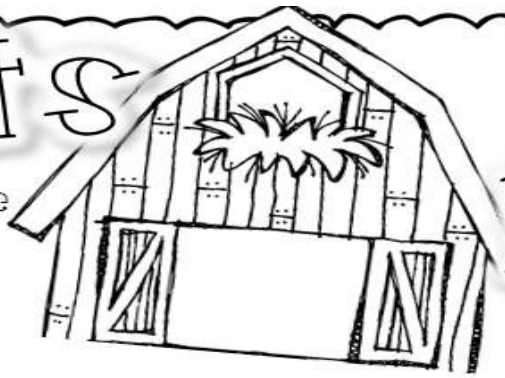

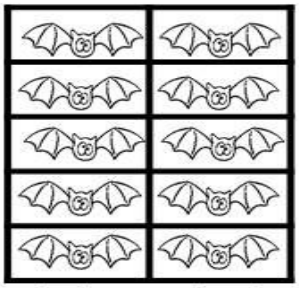

☐ + ☐ = 10

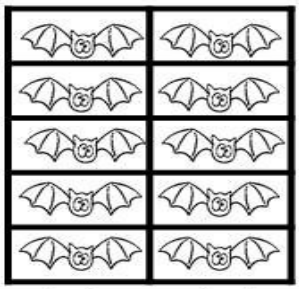

☐ + ☐ = 10

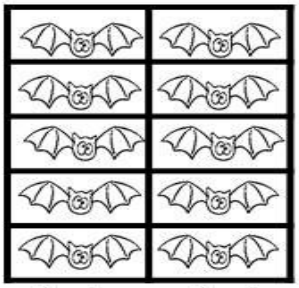

☐ + ☐ = 10

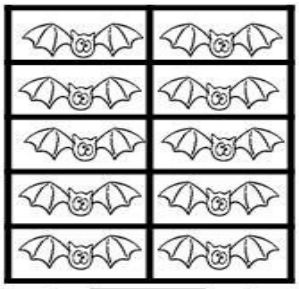

☐ + ☐ = 10

©KdrayJones2013