Student Name: _____ **Score:**

Picture Subtraction Worksheet - Fractions

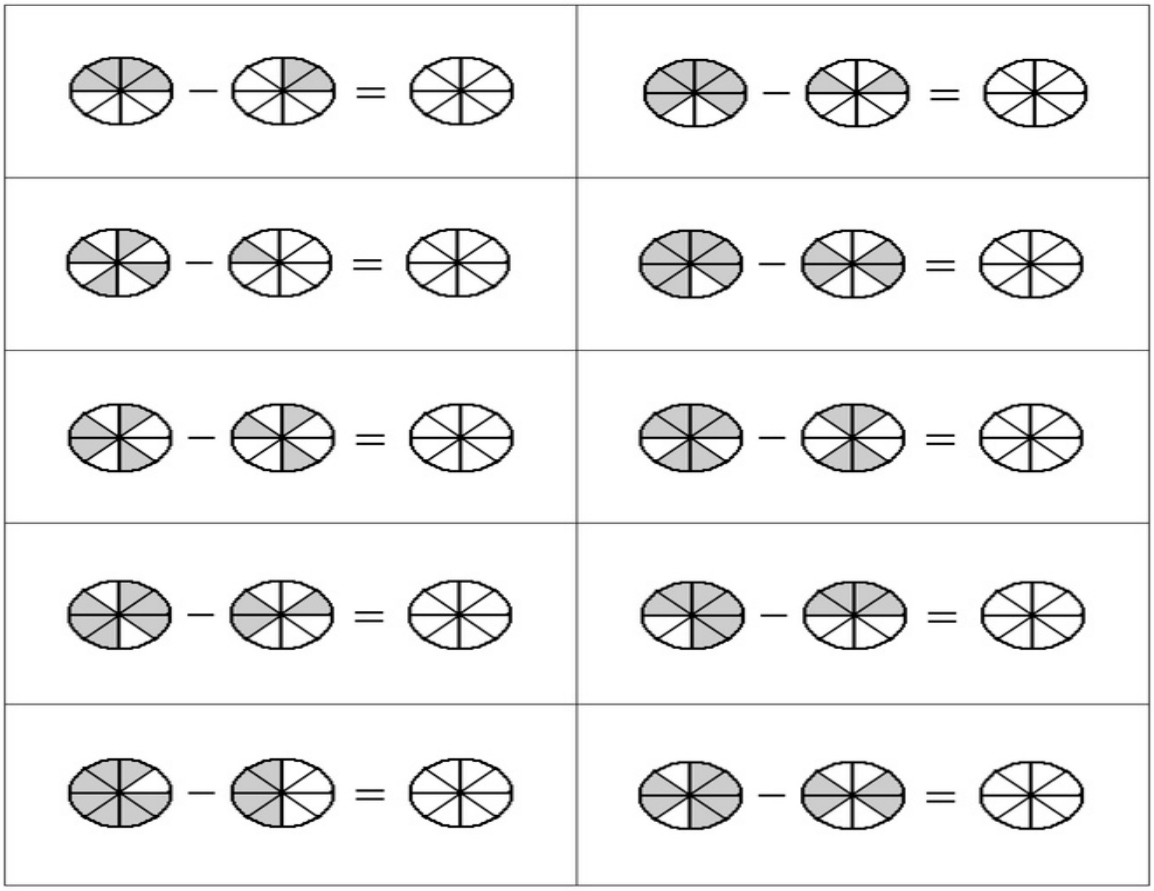

Shade the third picture in each group: