Name:

Spring Measurement

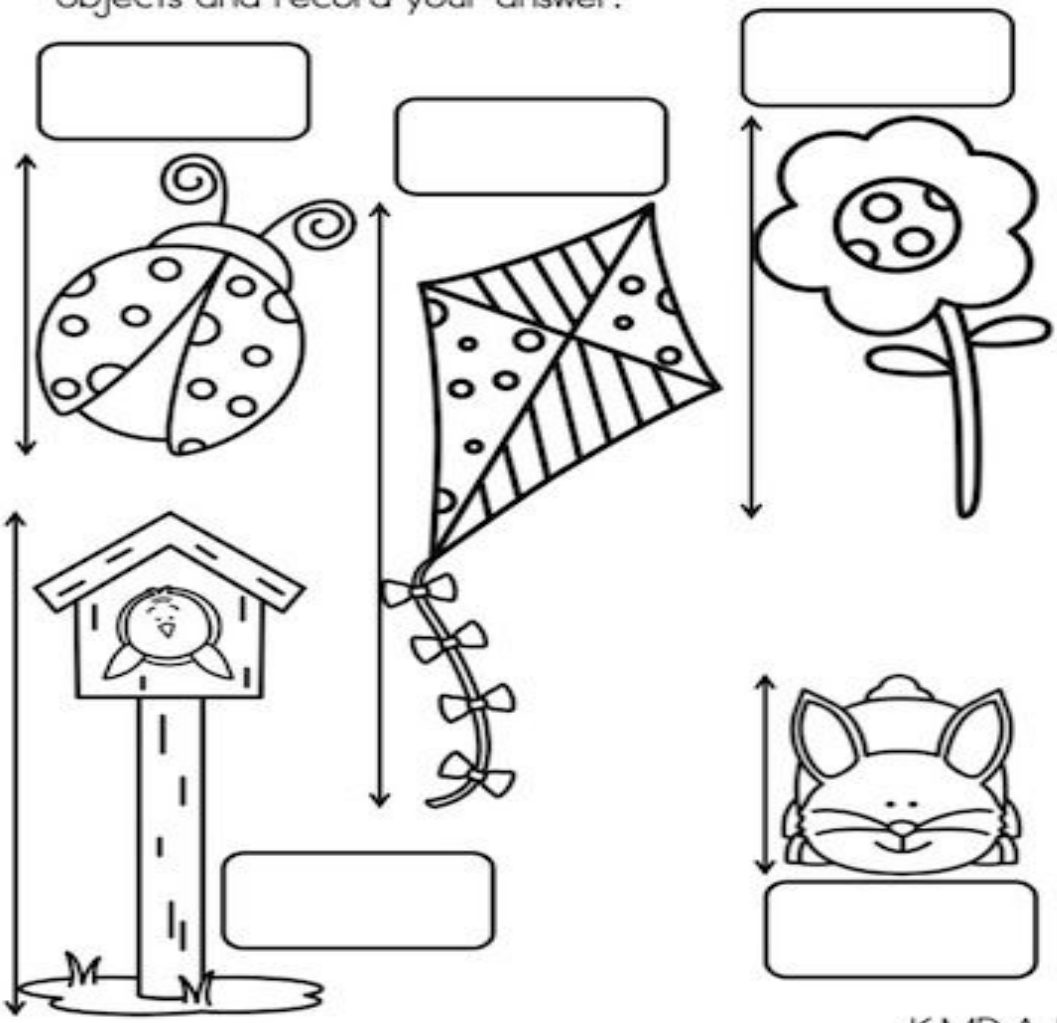

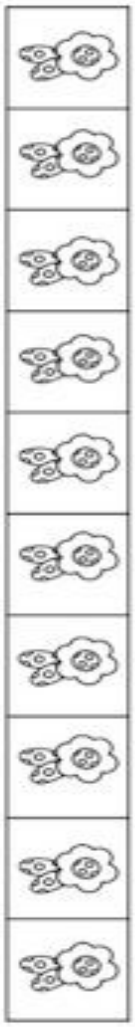

Cut out the flower ruler. Measure the Spring objects and record your answer.

K.MD.A.1