Name_____Date_____

Subtract the number of objects in the circle.

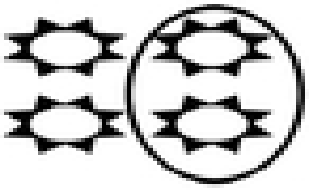

4 − 2 = ☐ s

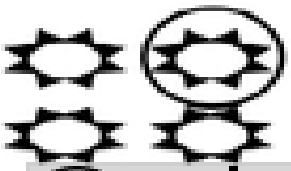

4 − 1 = ☐ s

© abcteach.com

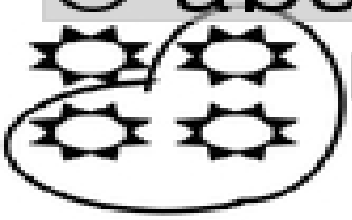

4 − 3 = ☐ s

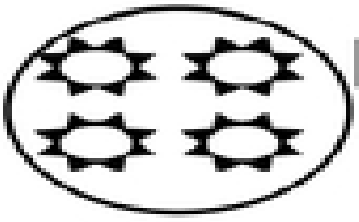

4 − 4 = ☐ s