Name: _____ Date: _____

Pre-Assessment

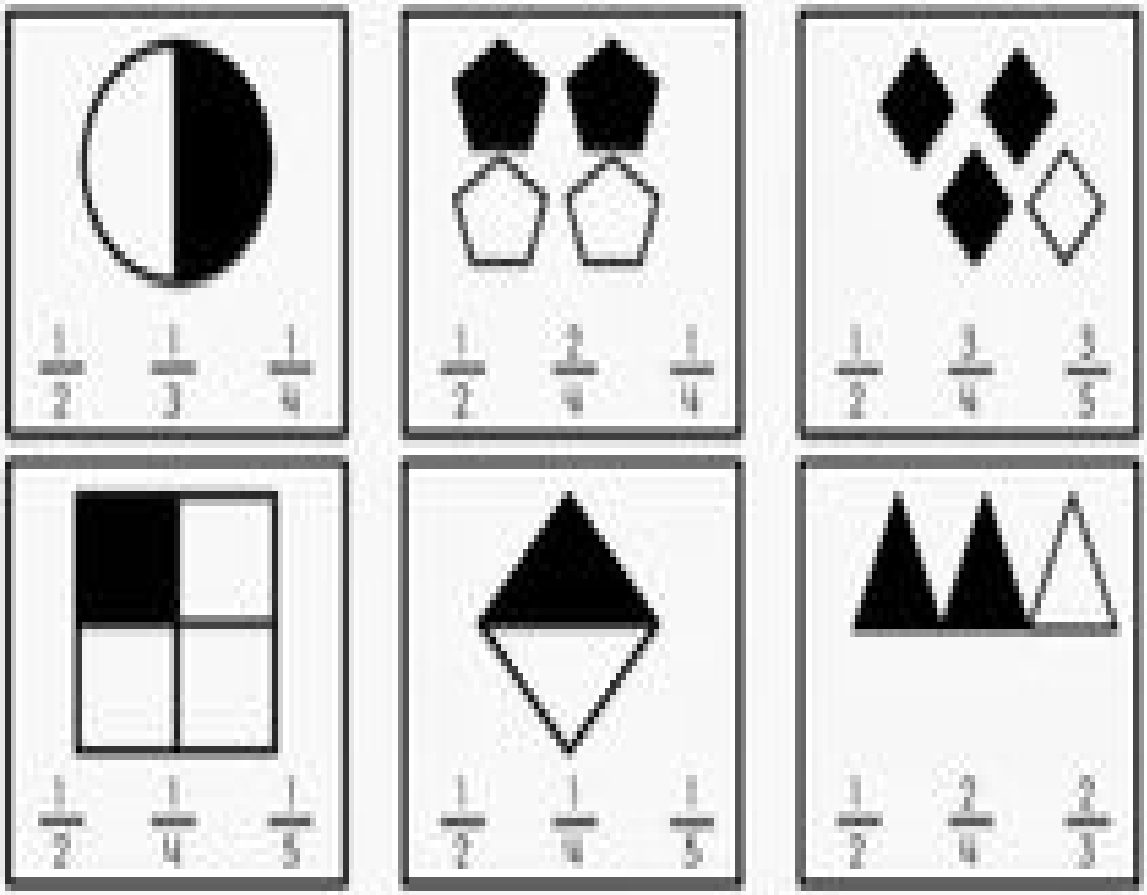

Look at the shapes. Circle the correct fraction.