3D Shape Challenge

	Shape	Write the correct numbers		
		Faces	Sides	Corners
	Cube			
	Sphere			
	Cylinder			
	Rectangular Prism			

© TeachMeMoreWeek.com