Name: _____ Date: _____

Use the number bonds to help you solve the problem.

__+3=9	__+1=5
__+2=8	4+__=10
6+__=8	7+__=10
__+2=7	9+__=10
__+5=10	2+__=5