Date:_____ Name:_____

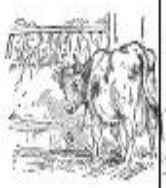	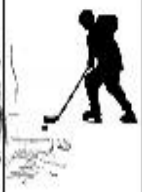	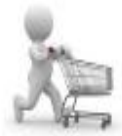	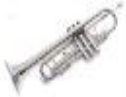	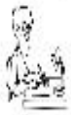	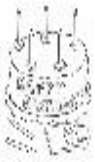	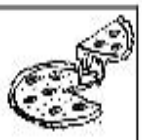
Sunday	Monday	Tuesday	Wednesday	Thursday	Friday	Saturday

Directions: Using the chart above answer the following questions below.

1.How many days of the week does Tom play sports?

2. What did Tom do on the day after Monday?

3. What is Tom going to eat on Saturday?