Name_____ Date_____

Write the numbers on the cards. Find the information for each set.

	Minimum _____ Maximum _____ Range _____ Mode _____ Median _____ Mean _____
	Minimum _____ Maximum _____ Range _____ Mode _____ Median _____ Mean _____
	Minimum _____ Maximum _____ Range _____ Mode _____ Median _____ Mean _____
	Minimum _____ Maximum _____ Range _____ Mode _____ Median _____ Mean _____