Name : _____ Score : _____

Teacher : _____ Date : _____

Find the measure of the missing angle.

1)

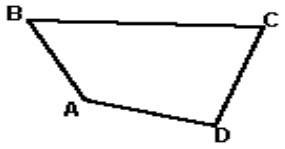

∠BAD _____ ∠BCD 71.4°
∠ABC 59.1° ∠CDA 96.2°

2)

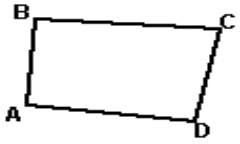

∠BAD 92.8° ∠BCD 82.0°
∠ABC 90.4° ∠CDA _____

3)

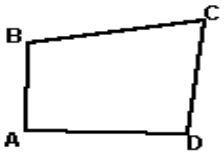

∠BAD 90.4° ∠BCD _____
∠ABC 100.5° ∠CDA 95.1°

4)

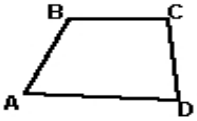

∠BAD 68.6° ∠BCD _____
∠ABC 114.5° ∠CDA 81.2°

5)

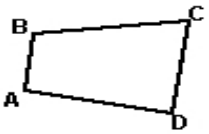

∠BAD _____ ∠BCD 75.8°
∠ABC 102.7° ∠CDA 86.7°

6)

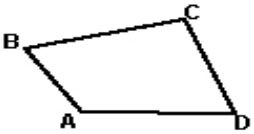

∠BAD 125.5° ∠BCD 99.2°
∠ABC _____ ∠CDA 66.7°

7)

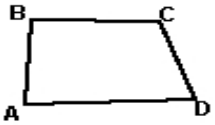

∠BAD 84.6° ∠BCD 110.4°
∠ABC _____ ∠CDA 72.6°

8)

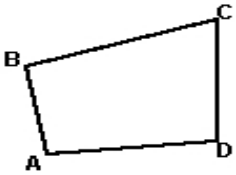

∠BAD 94.9° ∠BCD 72.3°
∠ABC 97.2° ∠CDA _____

9)

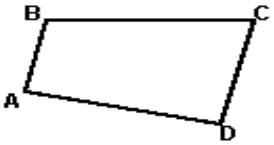

∠BAD 89.3° ∠BCD 76.0°
∠ABC 102.8° ∠CDA _____

10)

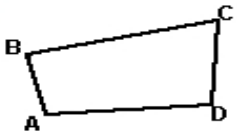

∠BAD 99.3° ∠BCD 73.7°
∠ABC _____ ∠CDA 97.7°

11)

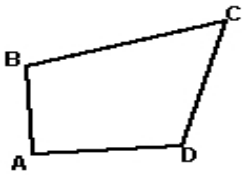

∠BAD _____ ∠BCD 58.3°
∠ABC 103.2° ∠CDA 109.3°

12)

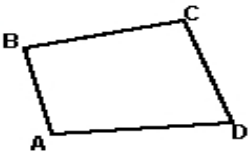

∠BAD 99.1° ∠BCD _____
∠ABC 88.8° ∠CDA 74.7°

Math-Aids.Com