




Graphing on a Coordinate Plane




Point A is at (-4, 3).




Point B is at (2, -5).




Point C is at (5, 1).




Point D is at (-1, 7).




Point E is at (3, -2).




Point F is at (7, 4).



Point G is at (-3, 9).



Point H is at (1, -4).



Point I is at (6, 2).