Hands On Equations Name _____

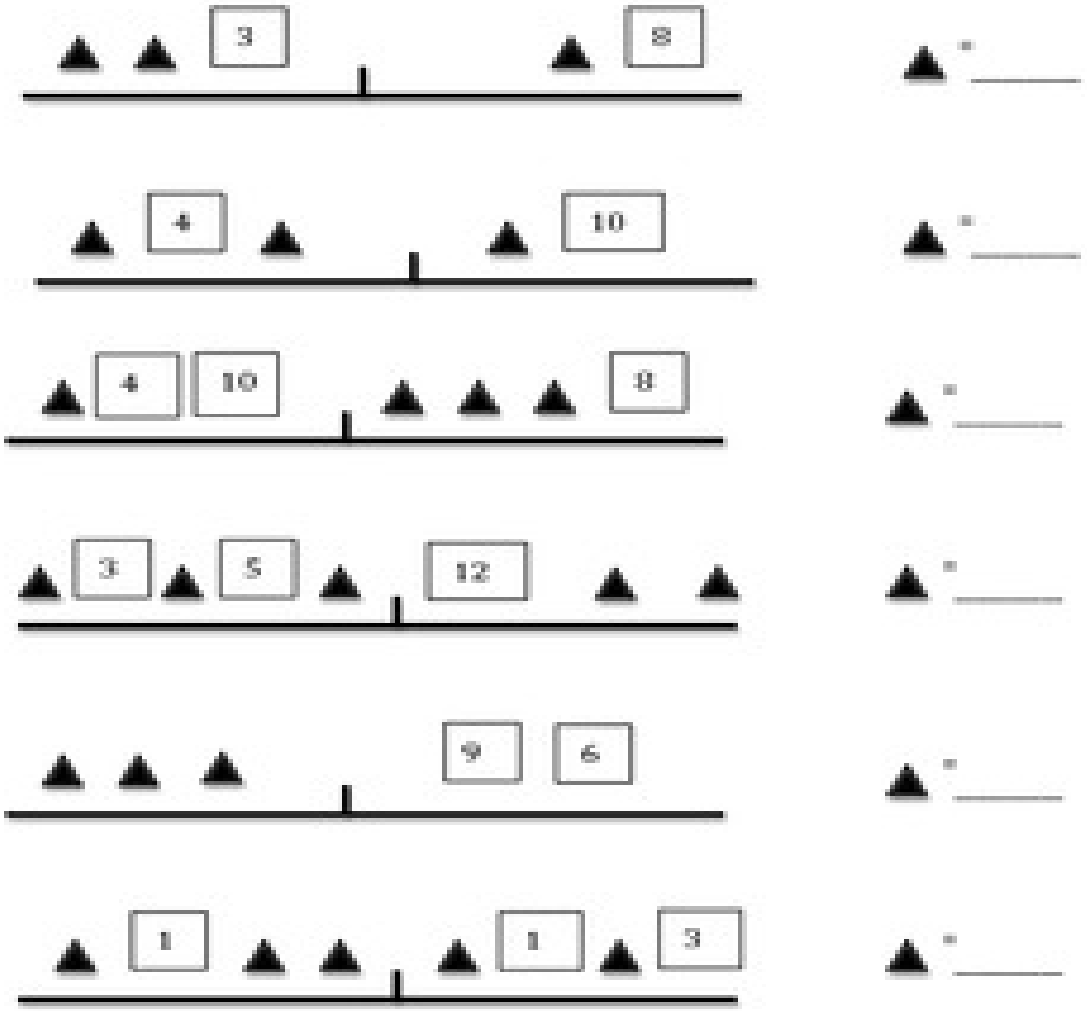