CIRCLES

Find the circumference of each figure. [Take π = 3.14]

5.

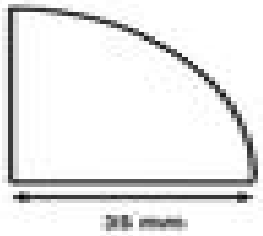

6.

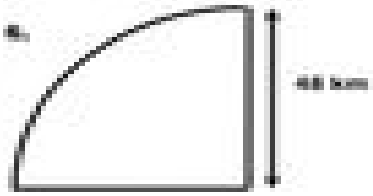

7.

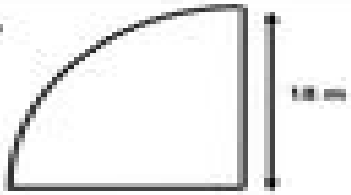

8.

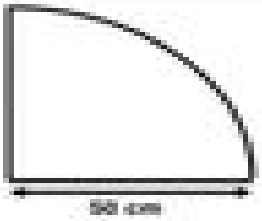