Name _____

Ways to make 10

Count the pips on each domino. Cut and paste number of pips to make a number sentence. Read each number sentence to your shoulder partner.

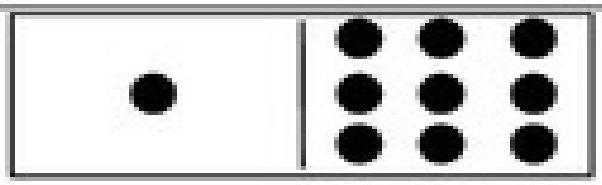

_____ + _____ = 10

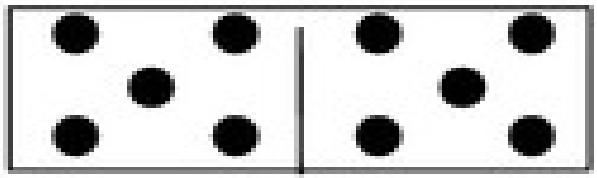

_____ + _____ = 10

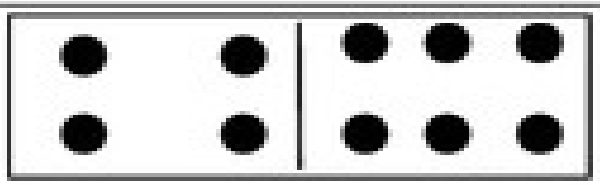

_____ + _____ = 10

5

1

5

4

9

6