Name : _____ Score : _____

Teacher : _____ Date : _____

Visually Adding Simple Fractions

1) 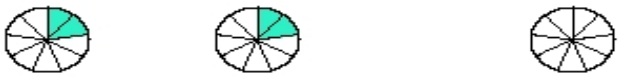

$\frac{2}{9} + \frac{2}{9} =$ _____

2) 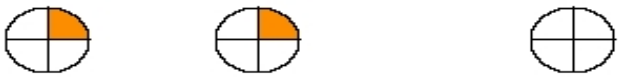

$\frac{1}{4} + \frac{1}{4} =$ _____

3) 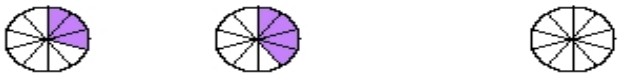

$\frac{3}{10} + \frac{4}{10} =$ _____

4) 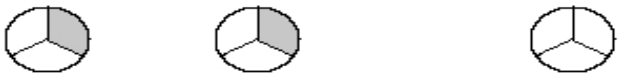

$\frac{1}{3} + \frac{1}{3} =$ _____

5) 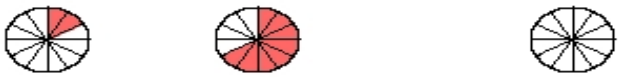

$\frac{2}{12} + \frac{8}{12} =$ _____

Math-Aids.Com