Write each missing number.

1				5
6				10
11				15
16				20
21				25
26				30

AMAZINGWORKSHEETS.BLOGSPOT.COM

www.Worksheetfun.com