Name: _____

# Find. Count. Write

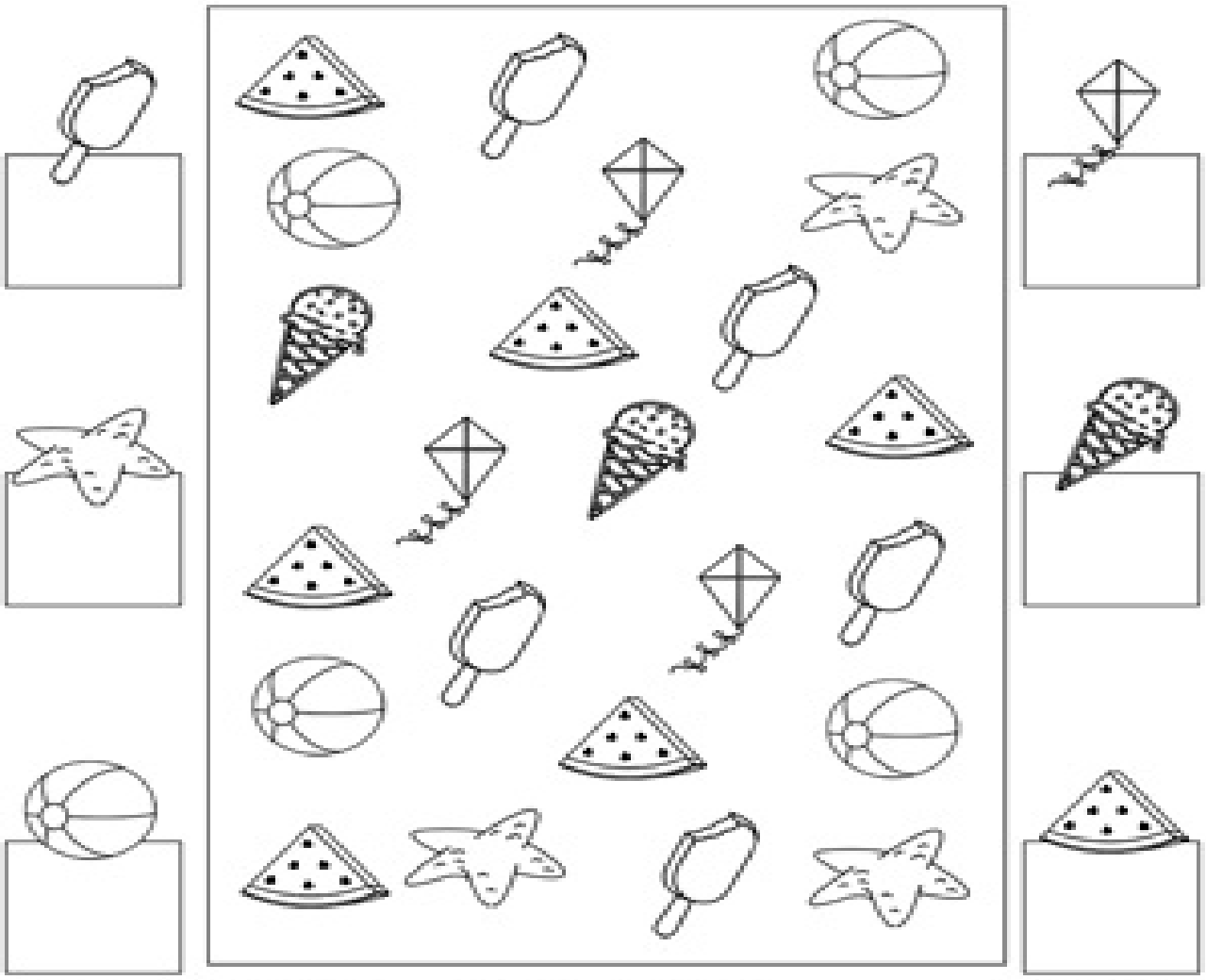

**Count and write the total number of each item listed below.**

Copyright www.myteachingstation.com