Counting Canadian Coins (A)

What is the value of each set of coins?

1.

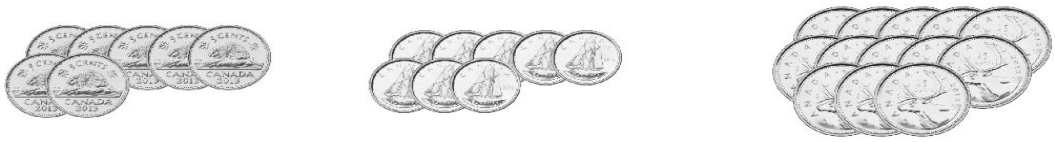

_____

2.

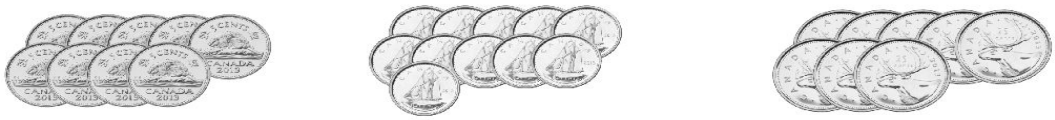

_____

3.

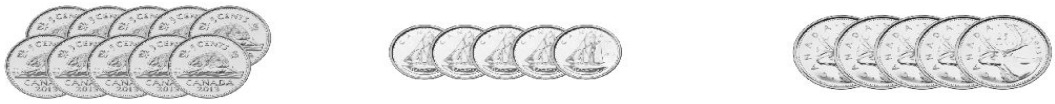

_____

Coin Image ©2013 Royal Canadian Mint – All Rights Reserved