Name:_____

CCSS 2.NBT.1 Understand place value
Primer, Prerequisite

Place Value

Directions: Write how many tens and ones. Then write the number.

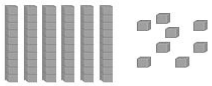 ___ tens ___ ones ____ + ____ = _____	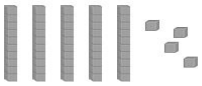 ___ tens ___ ones ____ + ____ = _____
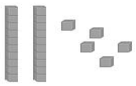 ___ tens ___ ones ____ + ____ = _____	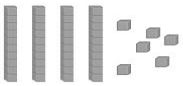 ___ tens ___ ones ____ + ____ = _____
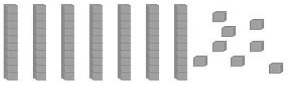 ___ tens ___ ones ____ + ____ = _____	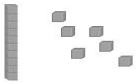 ___ tens ___ ones ____ + ____ = _____

© www.2ndgradeworksheets.net