Counting Coins Name: _____

Count each set of coins and write the answer.

1.	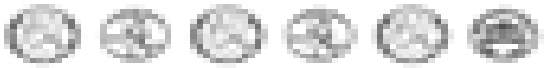	18¢
2.	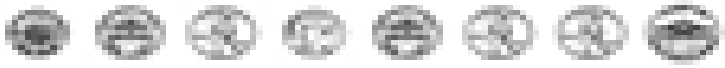	_____
3.	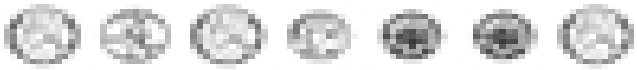	_____
4.	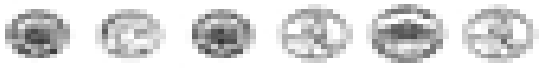	_____
5.	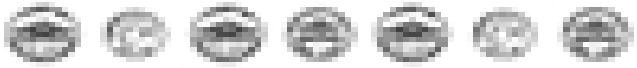	_____
6.	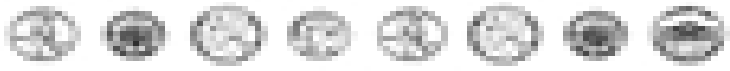	_____
7.	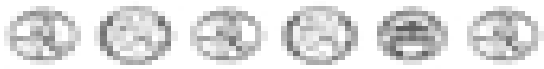	_____
8.	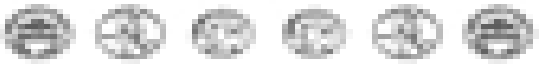	_____
9.	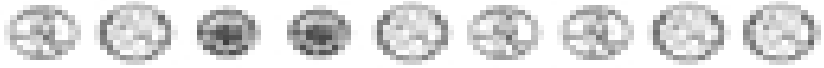	_____
10.	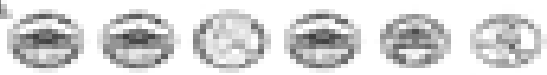	_____