Volume of Rectangular Pyramids

Calculate the volume of each rectangular pyramid. Round to the nearest tenth if necessary.

(1)

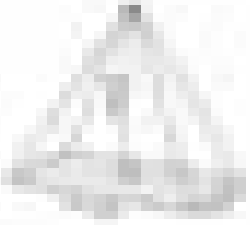

Volume = _____

(2)

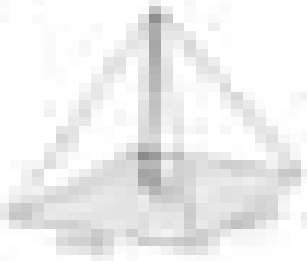

Volume = _____

(3)

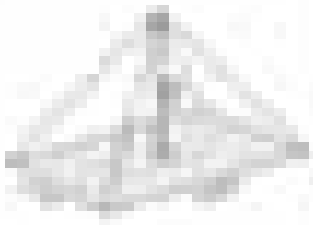

Volume = _____

(4)

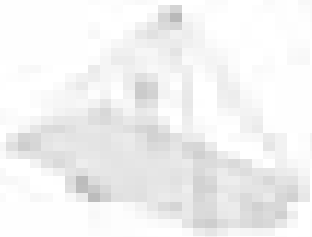

Volume = _____

(5)

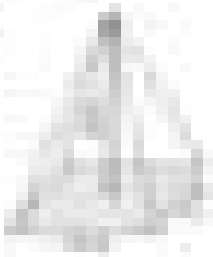

Volume = _____

(6)

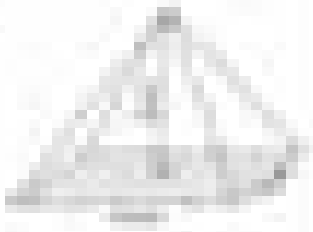

Volume = _____

(7)

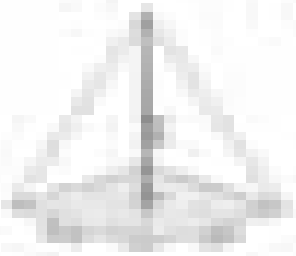

Volume = _____

(8)

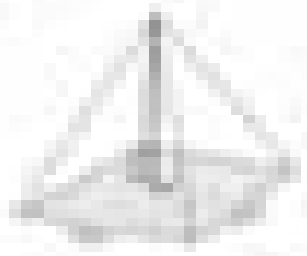

Volume = _____

(9)

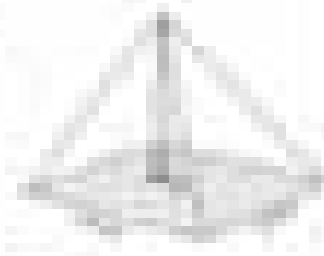

Volume = _____